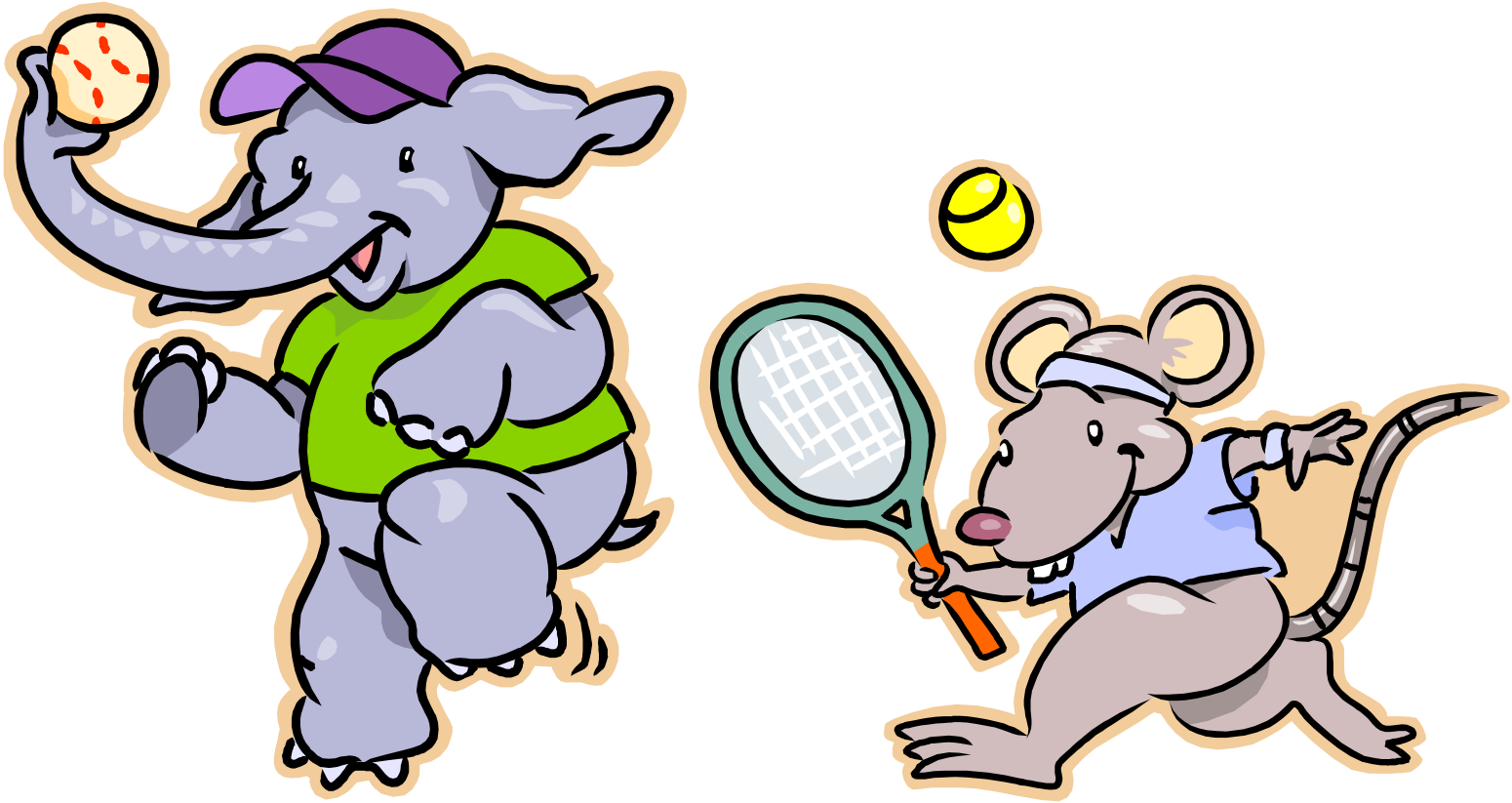

©2002-2003 www.beaconlearningcenter.com

Play Ball Worksheet **Name** _____

Circle the elephant if the answer will be larger than either number in the problem.
Circle the mouse if the answer will be smaller than either number in the problem.

Predict	**larger**	**smaller**
5 + 10 = ?		
8 – 7 = ?		
17 – 9 = ?		
8 + 2 = ?		
5 + 12 = ?		
14 – 8 = ?		
3 + 5 = ?		

©2002-2003 www.beaconlearningcenter.com